Przeczytaj. Uzupełnij ostatnie działanie.

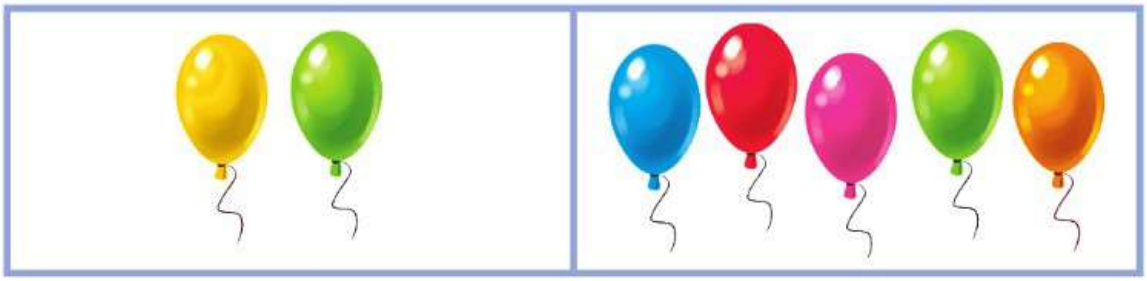

2 i 5 to 7

2	+	5	=	7

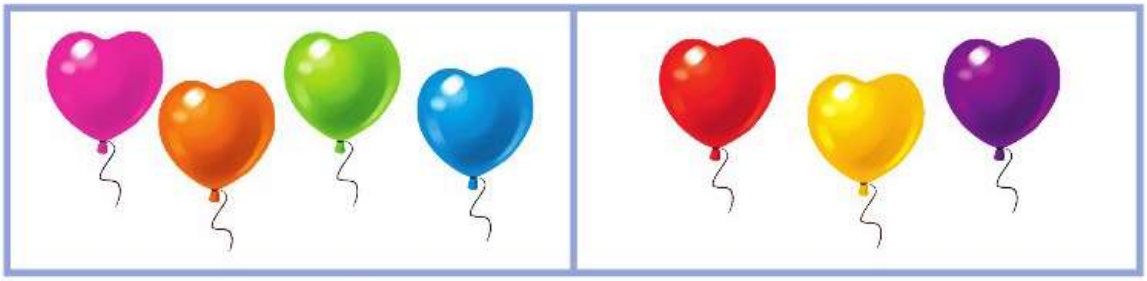

4 i 3 to 7

4	+	3	=	7

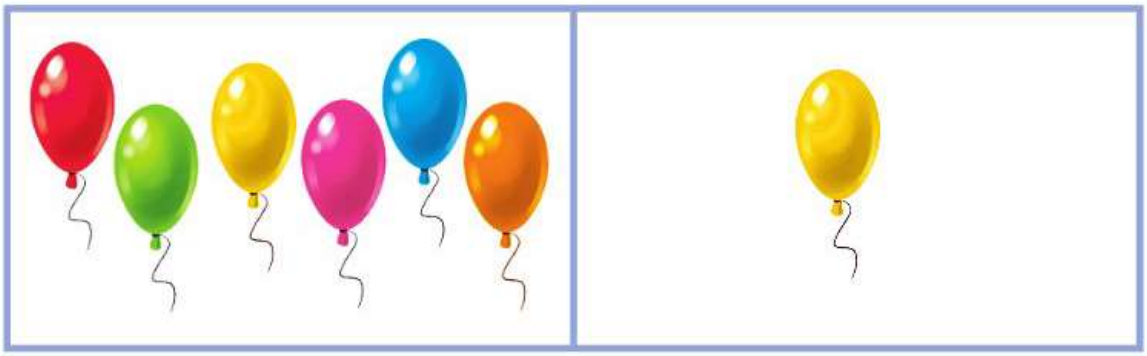

	+		=	

Policz kredki po lewej stronie i po prawej stronie. Wpisz odpowiednie liczby. Przeczytaj zapisy.

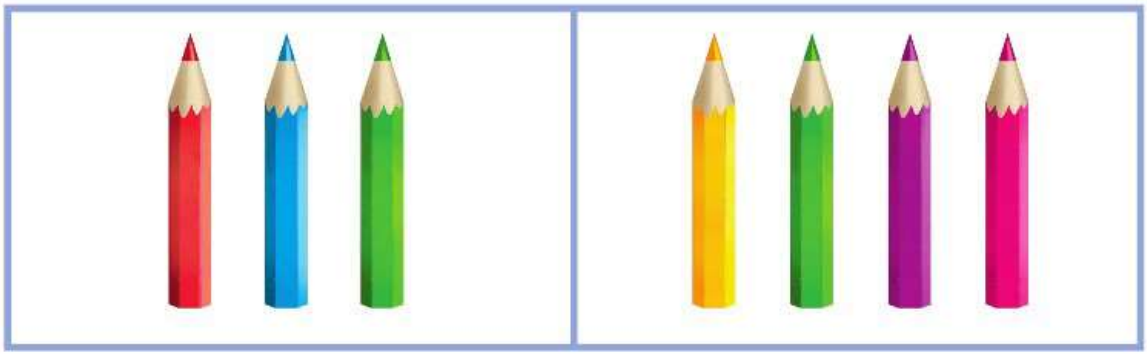

	+		=	

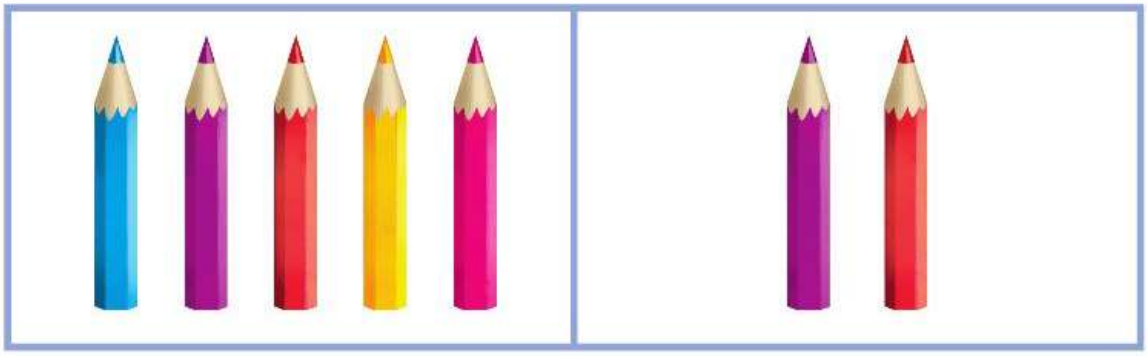

	+		=	

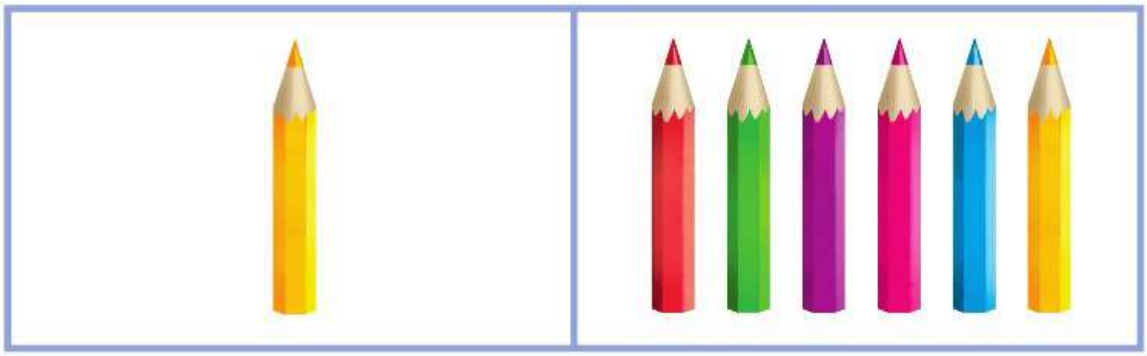

	+		=	